Basic Fractions – 1.6

Divide something into FIVE EQUAL PARTS and we get **"fifths."**

1.

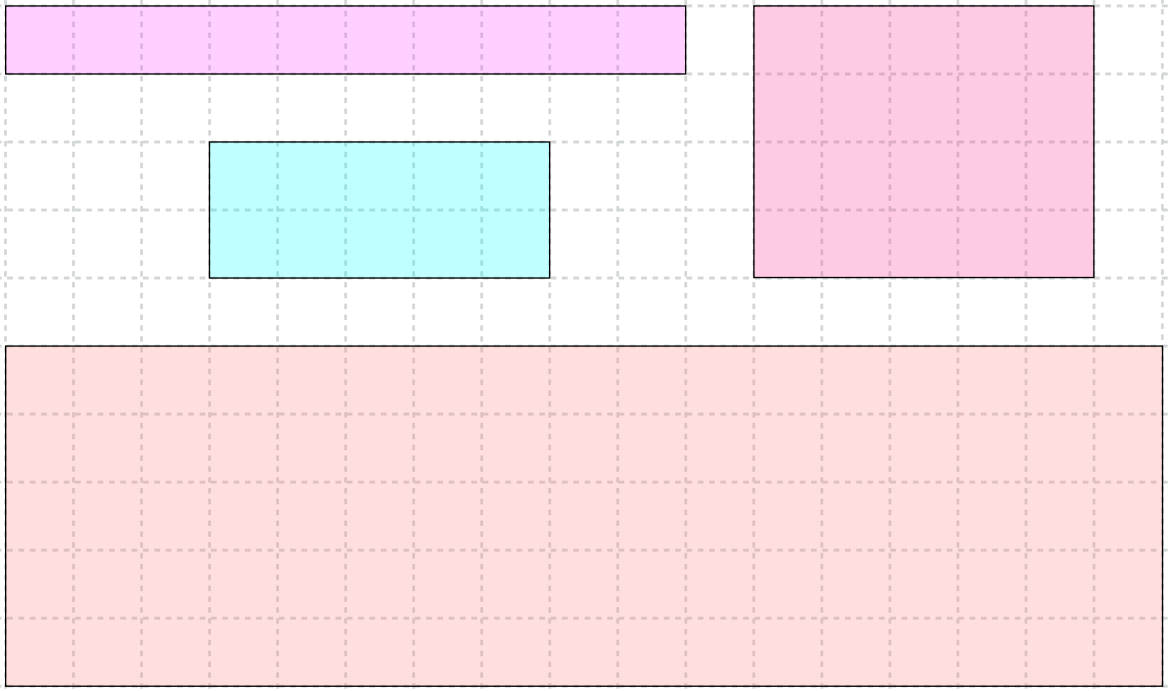

Divide each shape into **fifths.** Write "**one fifth**" on each part.

2.

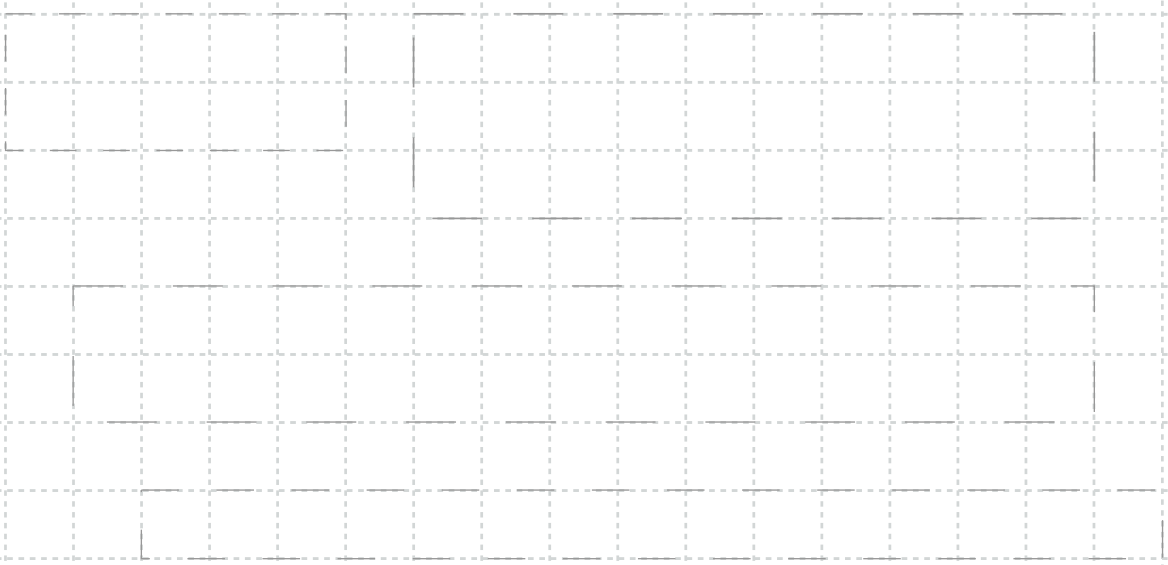

Outline the boxes. Then color one fifth **of each box.**

This page is one of many freely-shared math pages that have been created by Tyson Schoeber for use in the THRIVE program at Nootka School in Vancouver, Canada. The OpenDyslexic font by Abelardo Gonzalez is licensed under a Creative Commons Attribution 3.0 Unported License. For more free learning resources, check us out on the web at www.thrive4kids.ca. Last updated in February 2017.