Basic Fractions – 1.7

Look back to the work you did on the last few pages if you need help.

1.

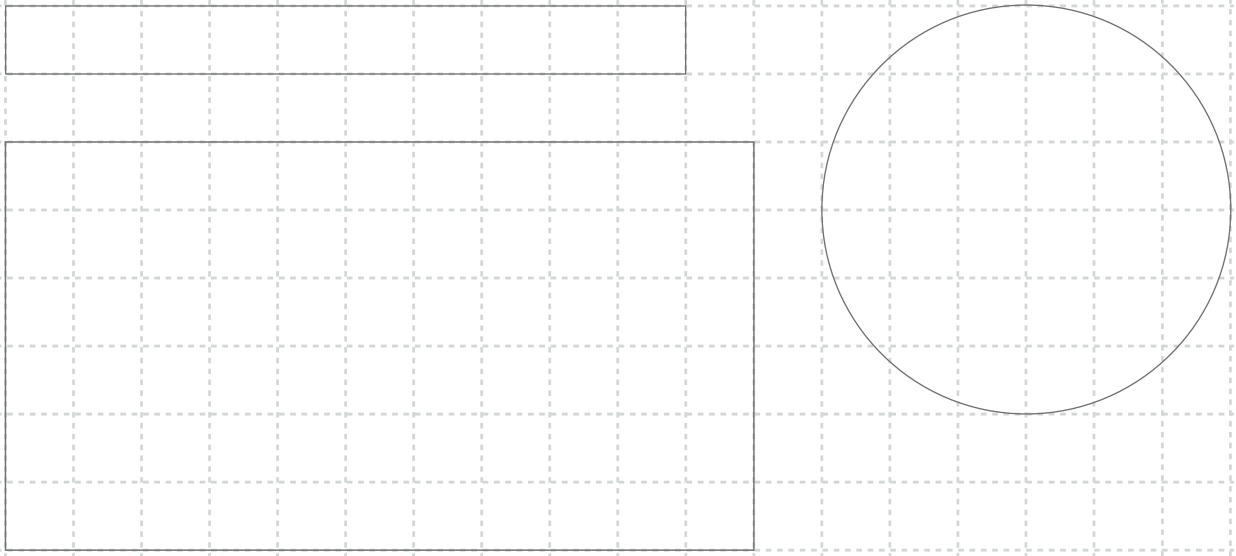

Color **one half** of these shapes.

2.

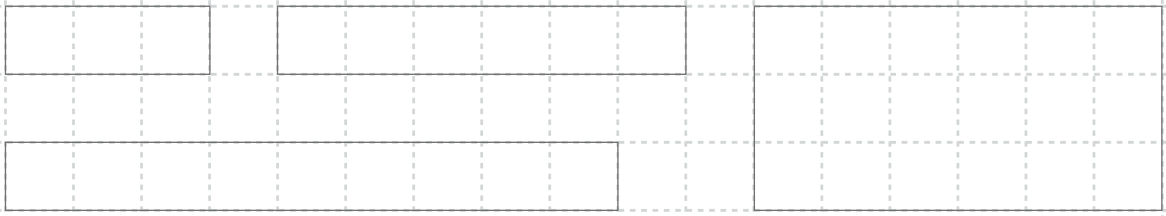

Color **one third** of these shapes.

3.

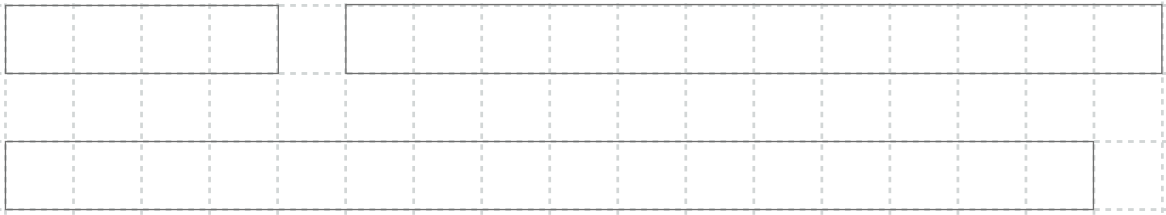

Color **one fourth** of these shapes.

This page is one of many freely-shared math pages that have been created by Tyson Schoeber for use in the THRIVE program at Nootka School in Vancouver, Canada. The OpenDyslexic font by Abelardo Gonzalez is licensed under a Creative Commons Attribution 3.0 Unported License. For more free learning resources, check us out on the web at www.thrive4kids.ca. Last updated in February 2017.