Learning To Divide – 1.1

Read the directions carefully.

1.

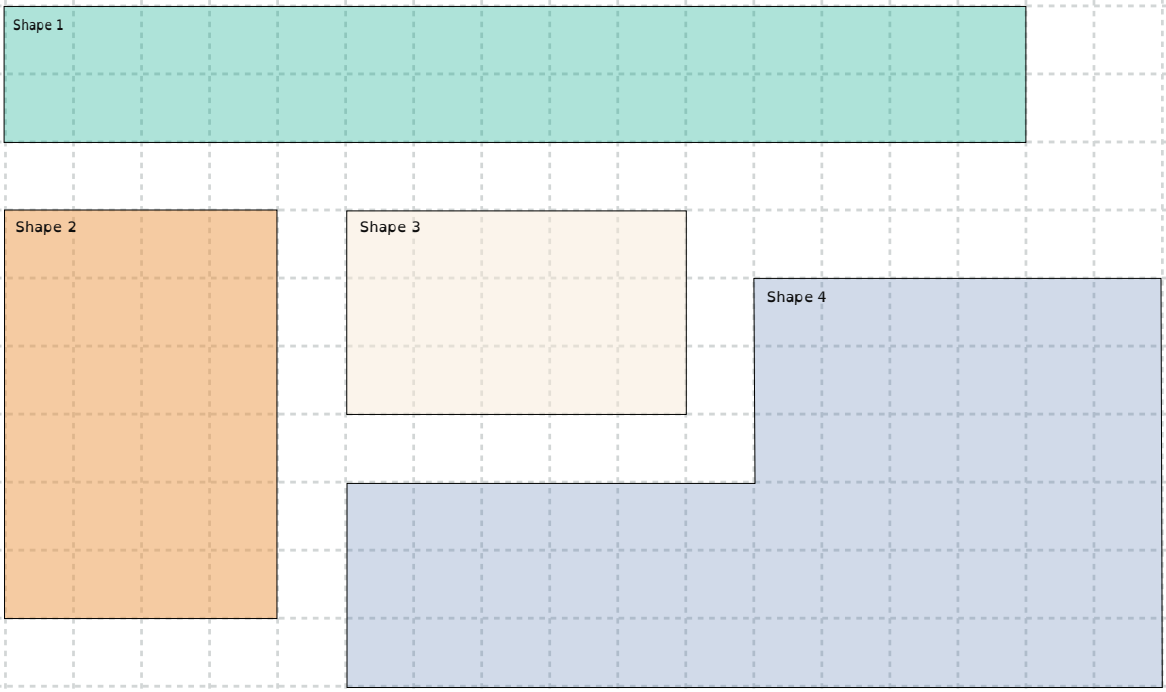

Divide each box into **THREE EQUAL PARTS.** Then number each part.

2.

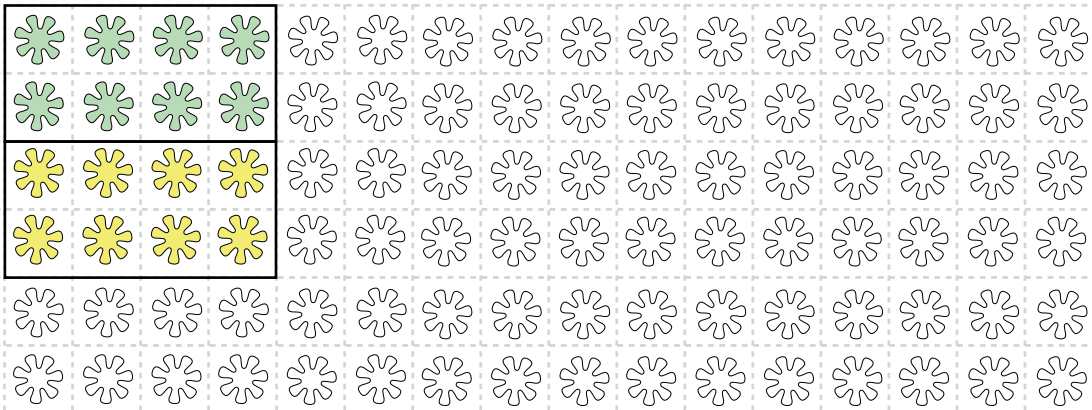

Draw a box around SETS OF EIGHT. Color and count up the sets.

HOW MANY sets of eight did you find? _____

This page is one of many freely-shared math pages that have been created by Tyson Schoeber for use in the THRIVE program at Nootka School in Vancouver, Canada. The OpenDyslexic font by Abelardo Gonzalez is licensed under a Creative Commons Attribution 3.0 Unported License. For more free learning resources, check us out on the web at www.thrive4kids.ca. Last updated in October 2016.