Learning To Divide – 1.10

Find the answers to these division questions and use the inverse operation to check your work.

1)

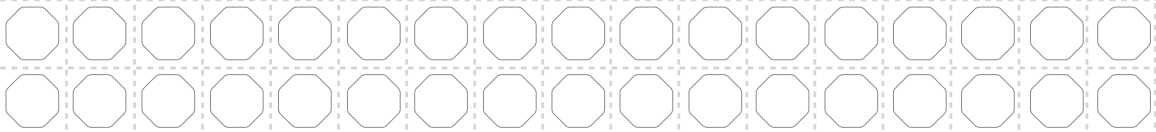

34 ÷ 3 =

Write the inverse operation: _____

2)

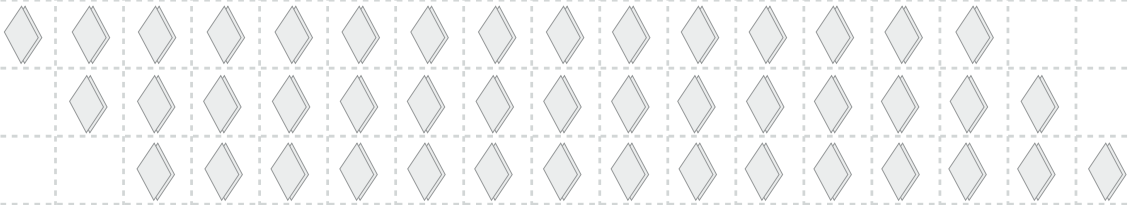

45 ÷ 6 =

Write the inverse operation: _____

3)

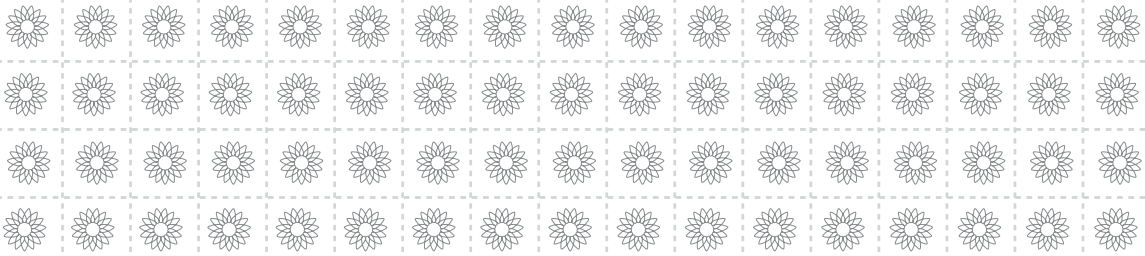

68 ÷ 5 =

Write the inverse operation: _____

This page is one of many freely-shared math pages that have been created by Tyson Schoeber for use in the THRIVE program at Nootka School in Vancouver, Canada. The OpenDyslexic font by Abelardo Gonzalez is licensed under a Creative Commons Attribution 3.0 Unported License. For more free learning resources, check us out on the web at www.thrive4kids.ca. Last updated in October 2016.